LO: Multiplication problems

Read the questions really carefully and answer the questions.

1.

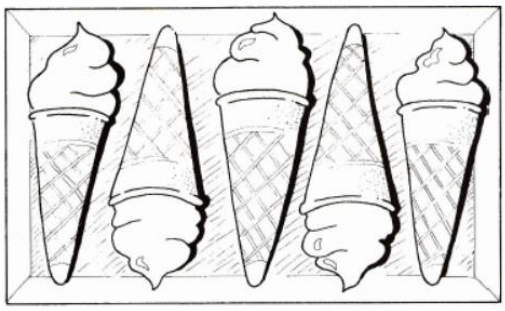

There are 5 ice-creams in a box.

Alex buys 7 boxes of ice-creams.

How many ice-creams does she buy altogether?

2.

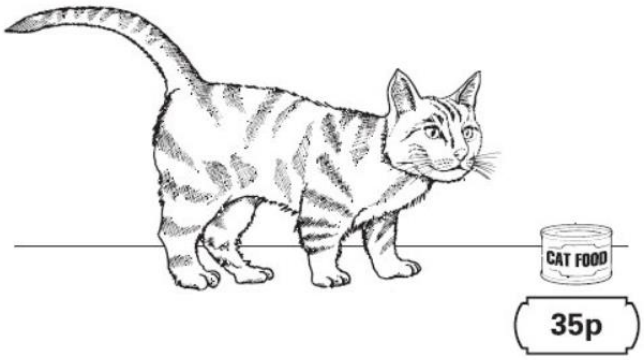

Sarah's cat eats one tin of this cat food each day.

How much does it cost to feed Sarah's cat for **7** days?

3.

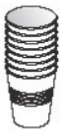

Plastic cups are sold in packs of 8

Amir needs 27 cups.

How many packs must he buy?

4.

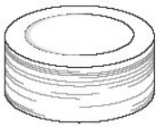

There are 30 paper plates in a pack.

Amir buys 2 packs.

He uses 37 plates.

How many plates are left?

5.

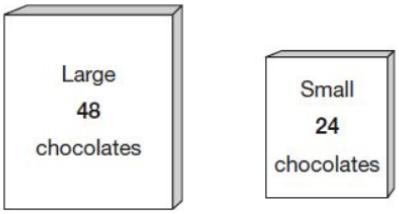

Ken buys 3 large boxes and 2 small boxes of chocolates.

Each large box has 48 chocolates. Each small box has 24 chocolates.

How many **chocolates** did Ken buy altogether?

6.

Here are five digit cards.

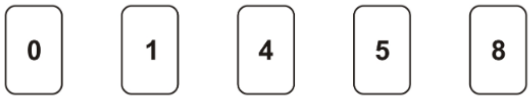

Use **all** five digit cards to make this correct.

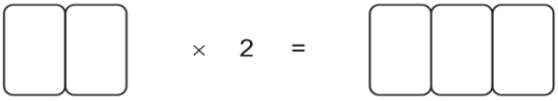